Volume of Shapes

I can find the volume of cubes and rectangular prisms.

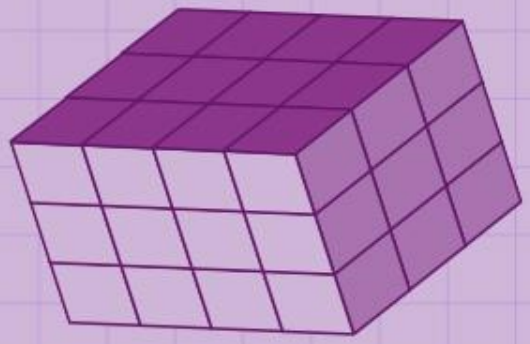

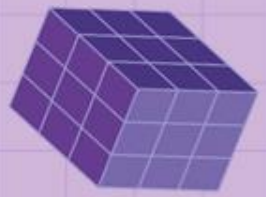

twinkl

twinkl Quality Standard Approved

Question 1

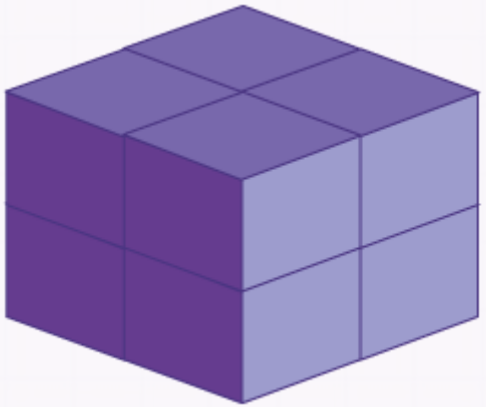

What is the volume of the shape?

Reveal the Answer

8 cubic units ✓

twinkl.com

Question 2

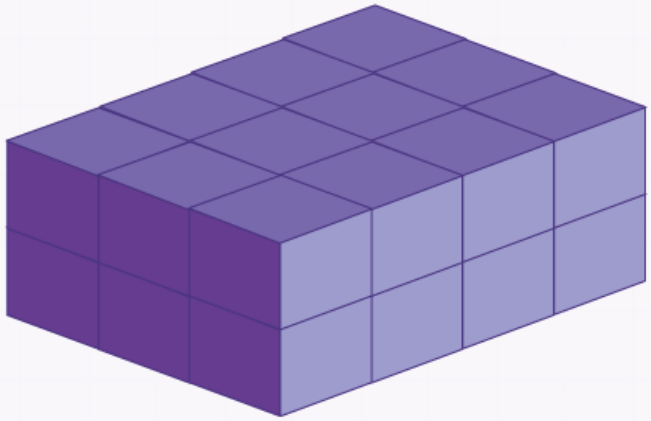

What is the volume of the shape?

Reveal the Answer

24 cubic units ✓

twinkl.com

Question 3

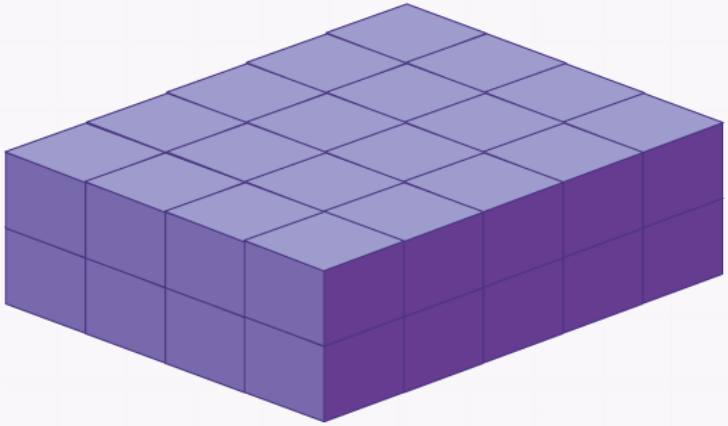

What is the volume of the shape?

Reveal the Answer

40 cubic units ✓

twinkl.com

Question 4

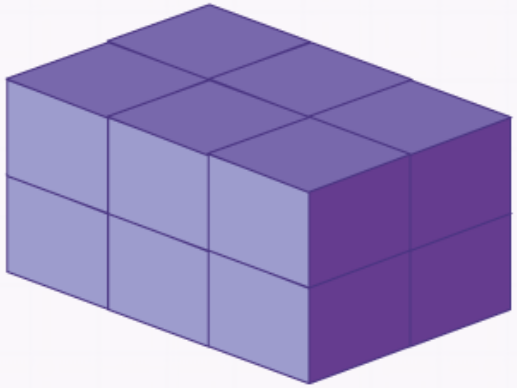

What is the volume of the shape?

Reveal the Answer

12 cubic units ✓

twinkl.com

Question 5

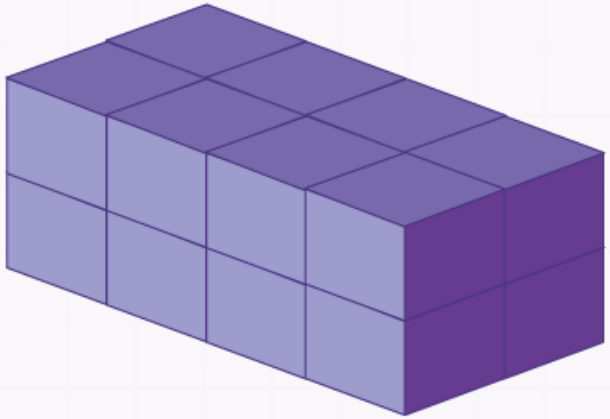

What is the volume of the shape?

Reveal the Answer

16 cubic units ✓

twinkl.com

Question 6

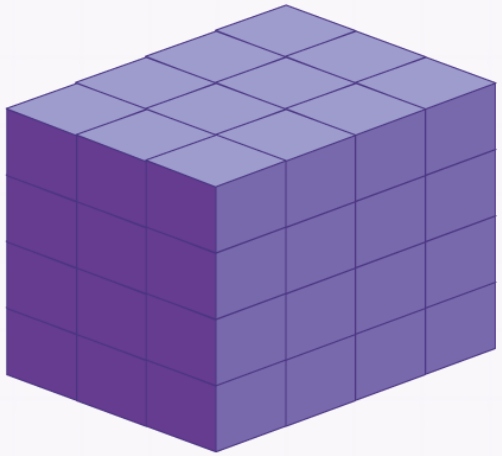

What is the volume of the shape?

Reveal the Answer

48 cubic units ✓

twinkl.com

Question 7

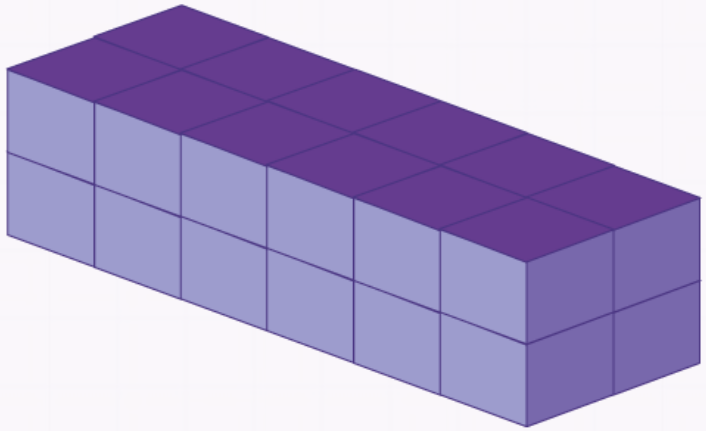

What is the volume of the shape?

Reveal the Answer

24 cubic units ✓

twinkl.com

Question 8

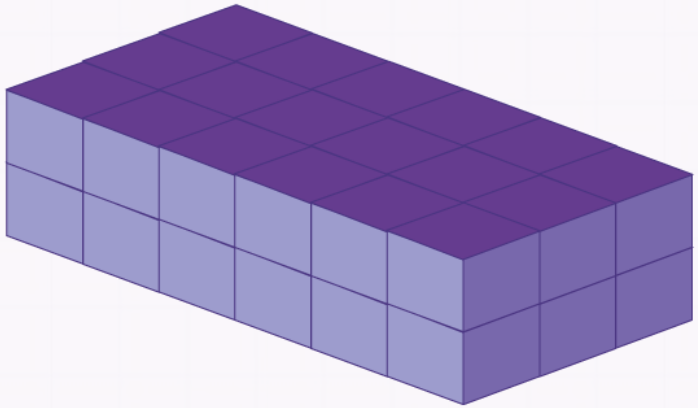

What is the volume of the shape?

Reveal the Answer

36 cubic units ✓

twinkl.com

Question 9

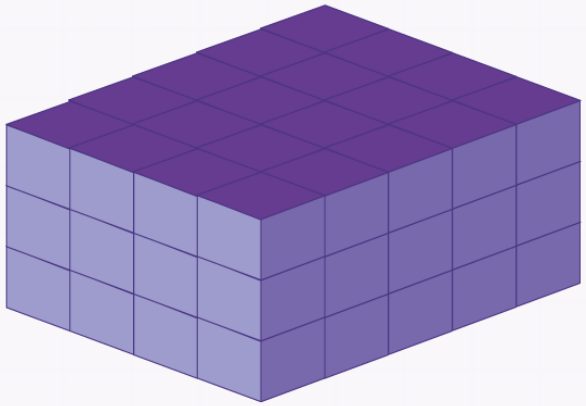

What is the volume of the shape?

Reveal the Answer

60 cubic units ✓

twinkl.com

Question 10

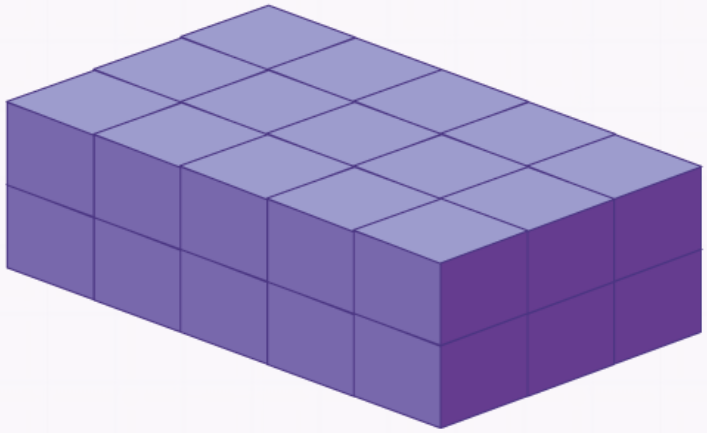

What is the volume of the shape?

Reveal the Answer

30 cubic units ✓

twinkl.com

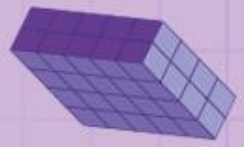
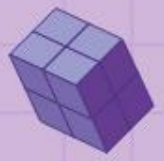
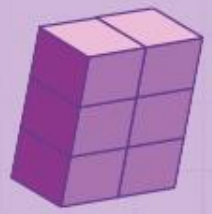
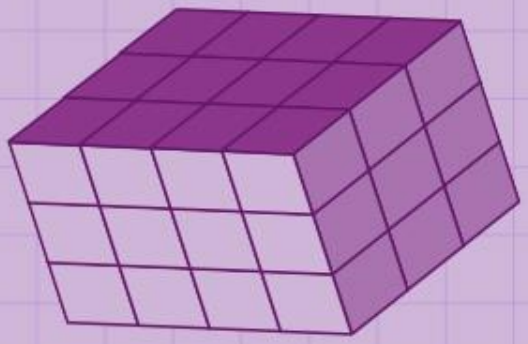
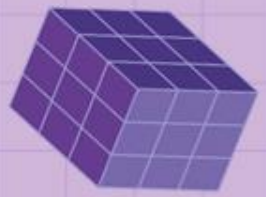
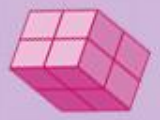